BÀI 26: Đo độ dài

1. a)

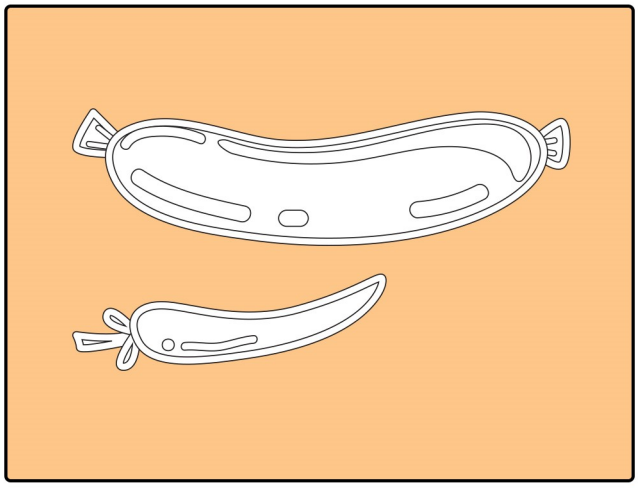

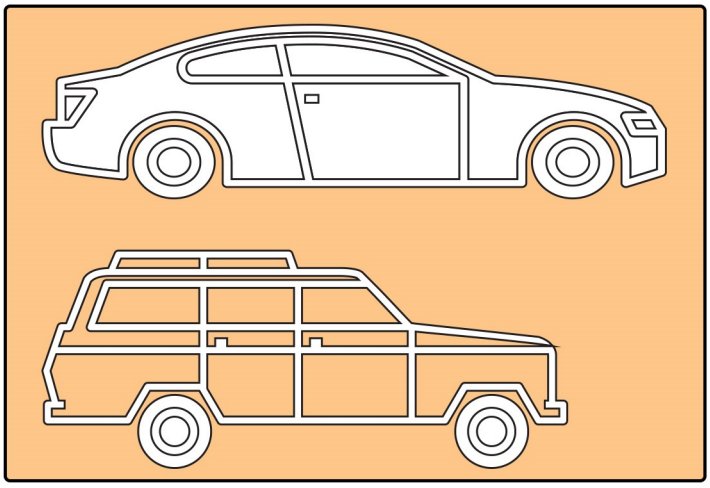

Tô màu vào vật ngắn hơn.

b)

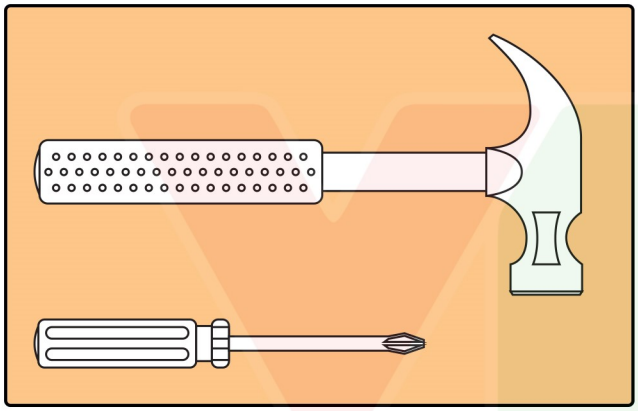

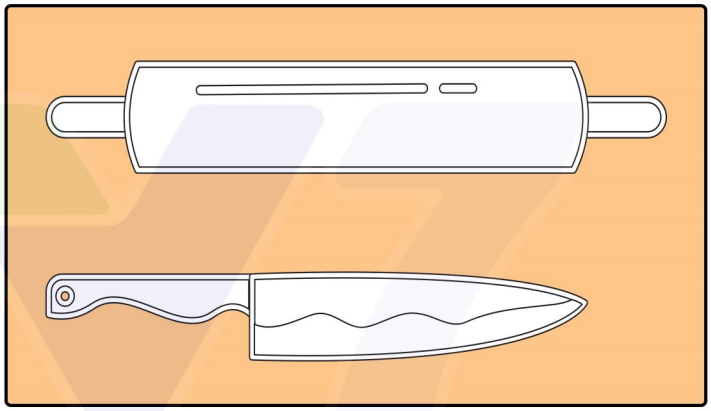

Tô màu vào vật dài hơn.

2. a)

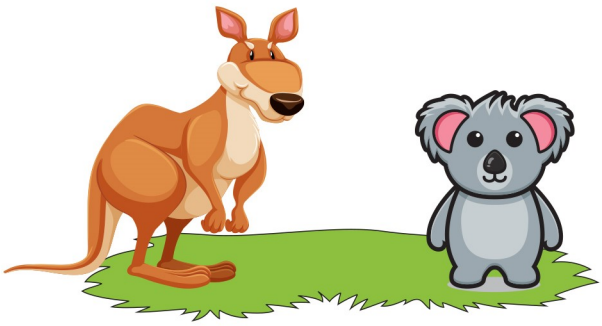

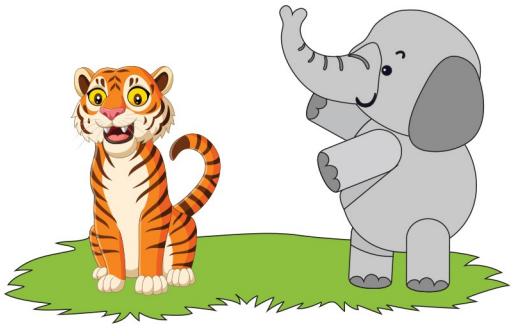

Khoanh vào con vật cao hơn trong mỗi cặp.

b)

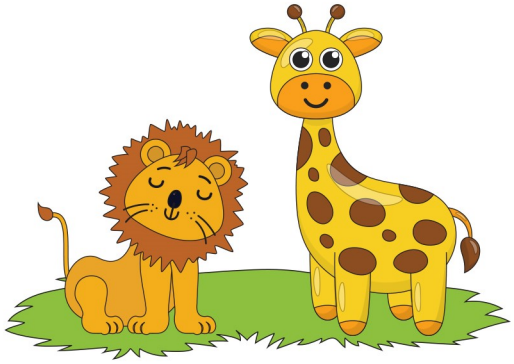

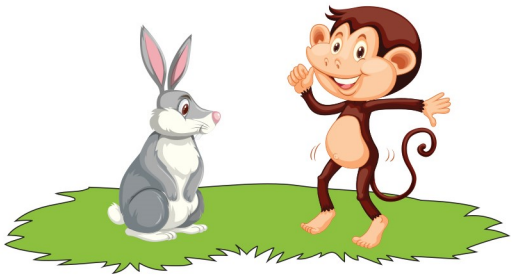

Khoanh vào con vật thấp hơn trong mỗi cặp.

Kho Phiếu bài tập tại website: vtv7.vtv.vn

BÀI 26: Đo độ dài

3. a)

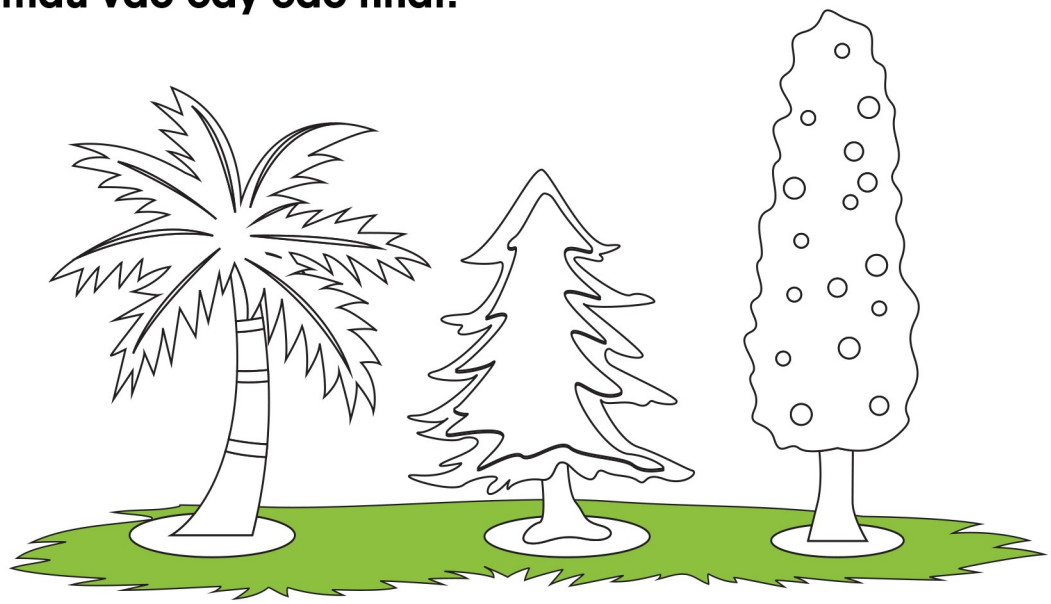

Tô màu vào cây cao nhất.

b)

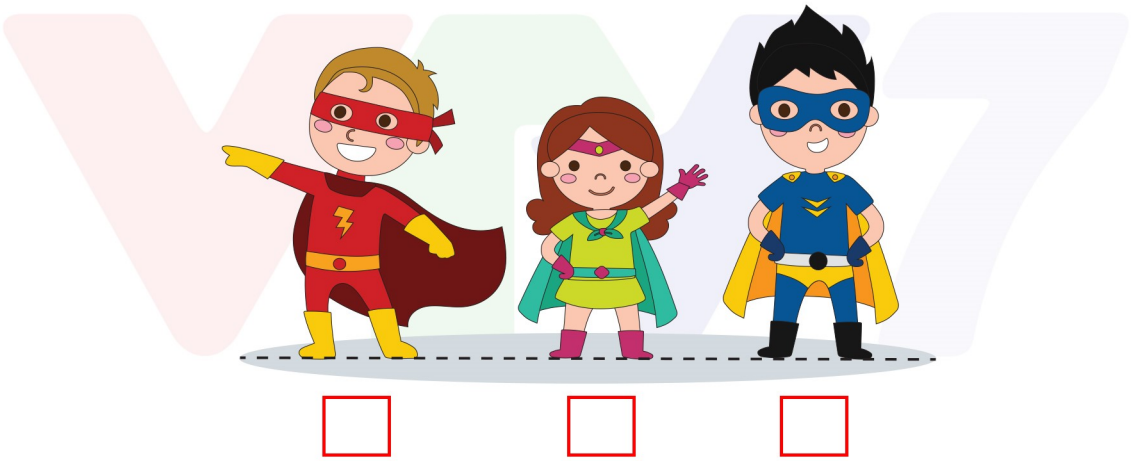

Đánh dấu x vào bạn thấp nhất.

4. Số?

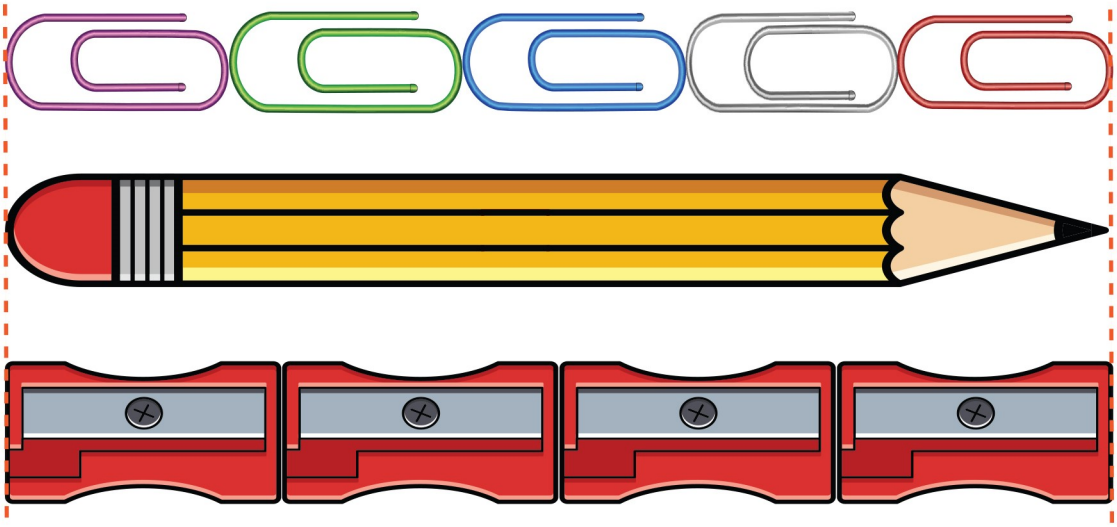

Bút chì dài ☐ cái ghim giấy. **Bút chì dài ☐ gọt bút chì.**

Kho Phiếu bài tập tại website: vtv7.vtv.vn

5.

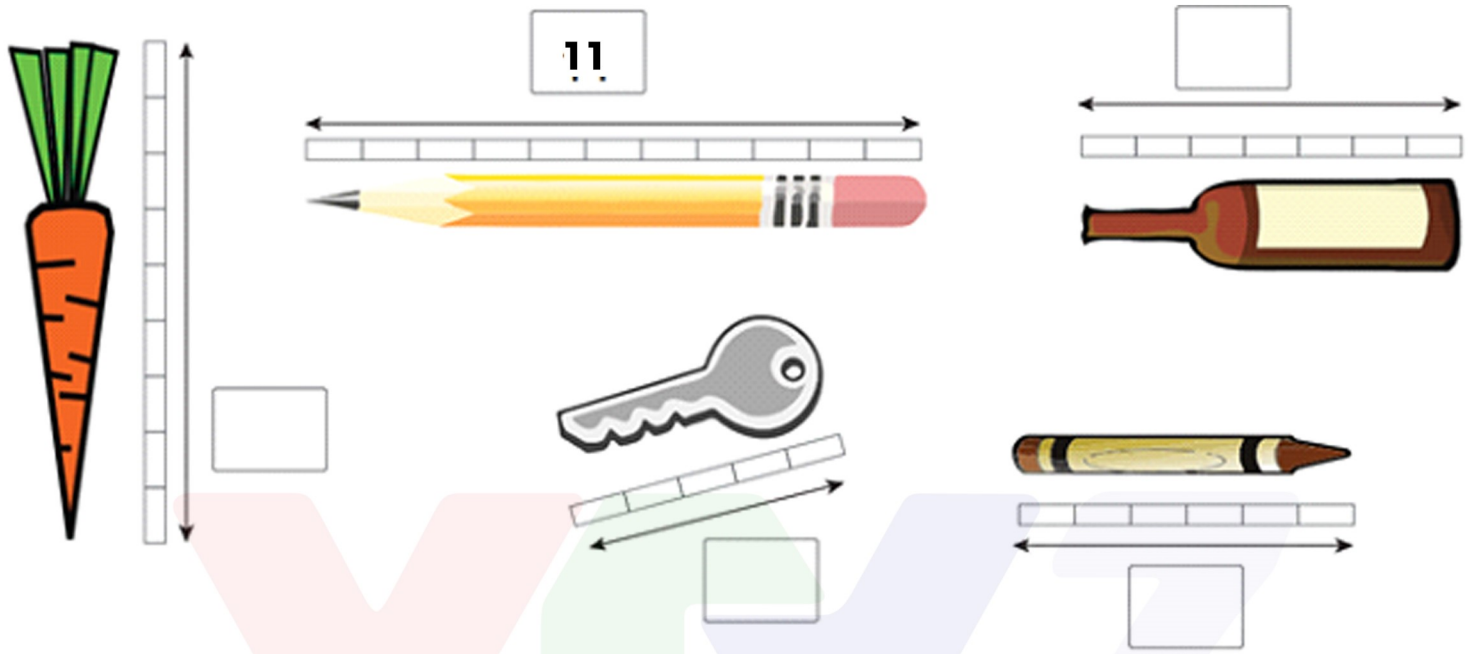

Viết số thích hợp chỉ chiều dài của các vật vào ô trống (theo mẫu):

BÀI 26: Đo độ dài

1. a)

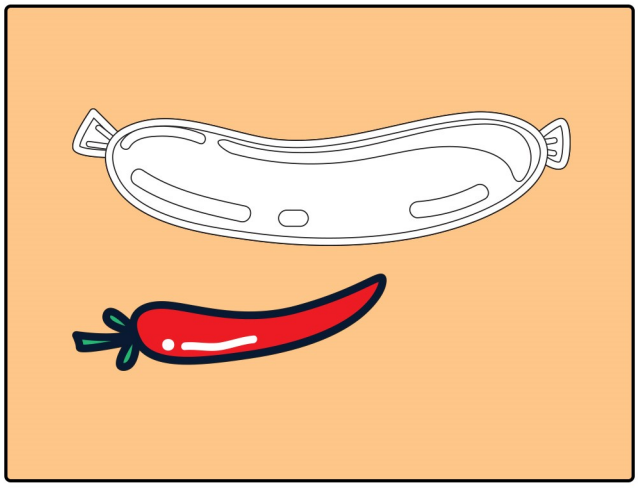

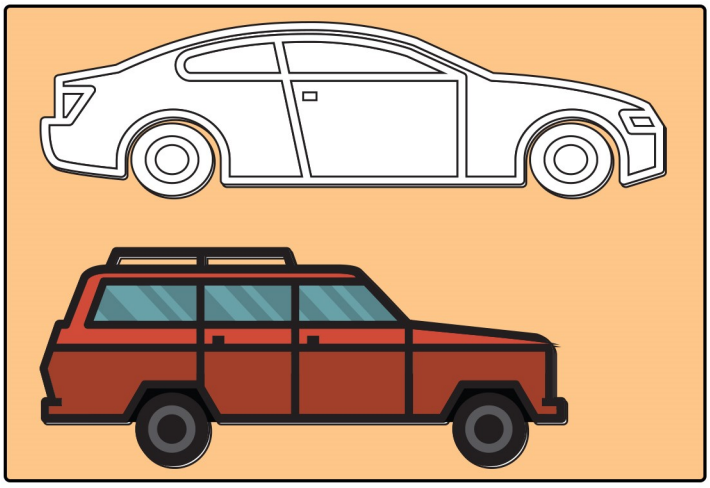

Tô màu vào vật ngắn hơn.

b)

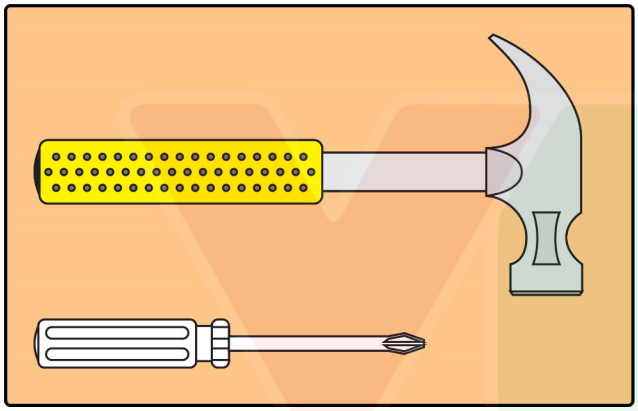

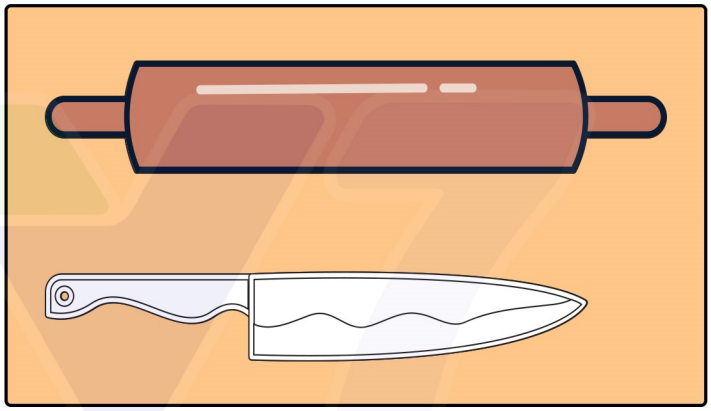

Tô màu vào vật dài hơn.

2. a)

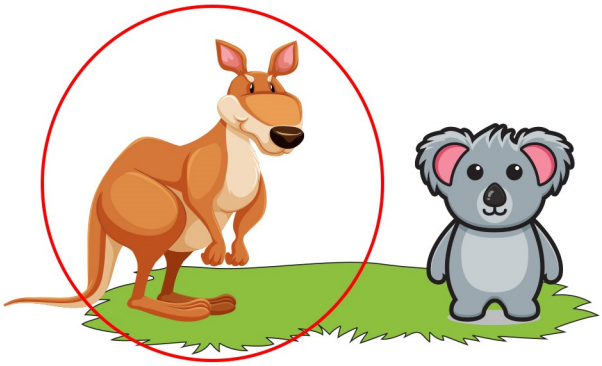

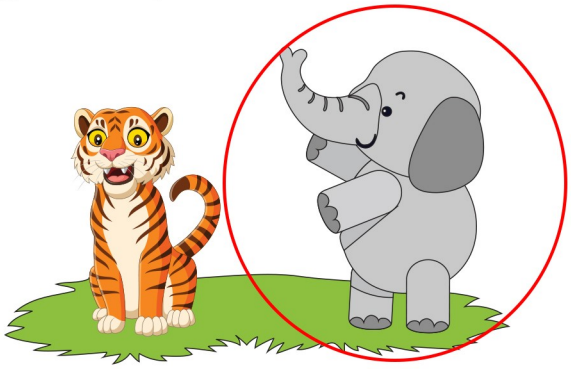

Khoanh vào con vật cao hơn trong mỗi cặp.

b)

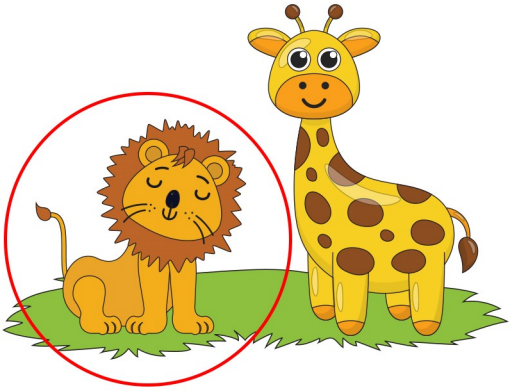

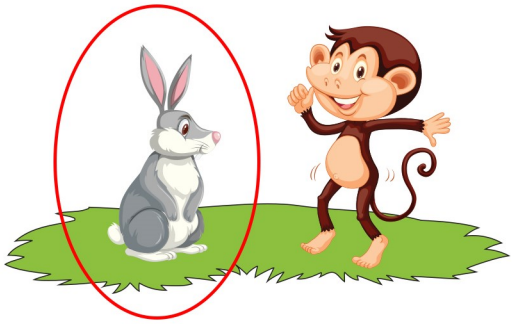

Khoanh vào con vật thấp hơn trong mỗi cặp.

Kho Phiếu bài tập tại website: vtv7.vtv.vn

BÀI 26: Đo độ dài

3. a)

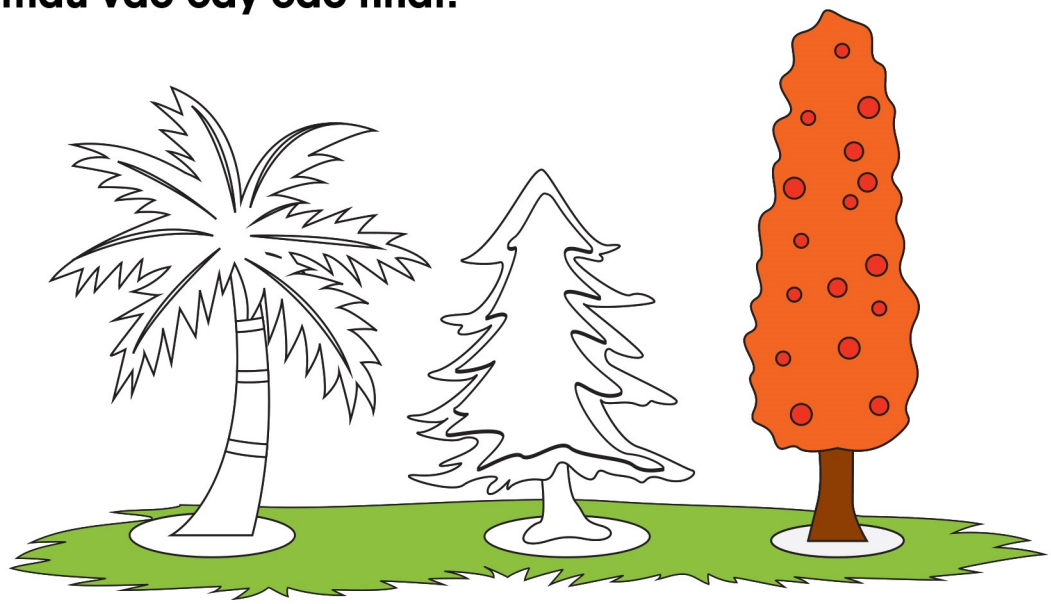

Tô màu vào cây cao nhất.

b)

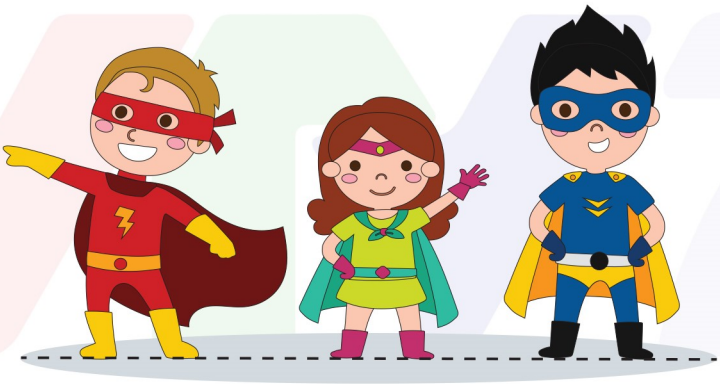

Đánh dấu x vào bạn thấp nhất.

☐ X ☐

4. Số?

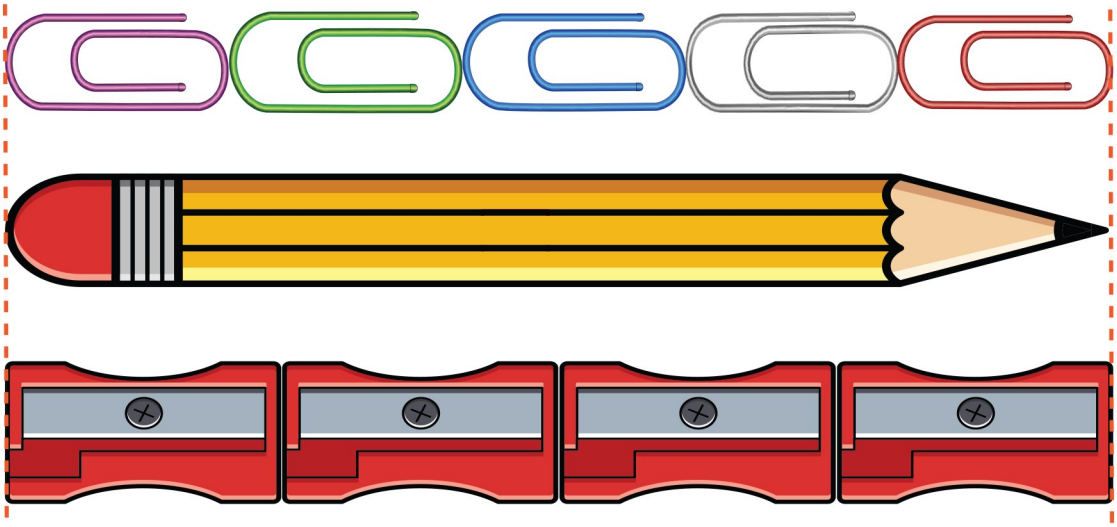

Bút chì dài 5 **cái ghim giấy.** **Bút chì dài** 4 **gọt bút chì.**

Kho Phiếu bài tập tại website: vtv7.vtv.vn

BÀI 26: Đo độ dài

5.

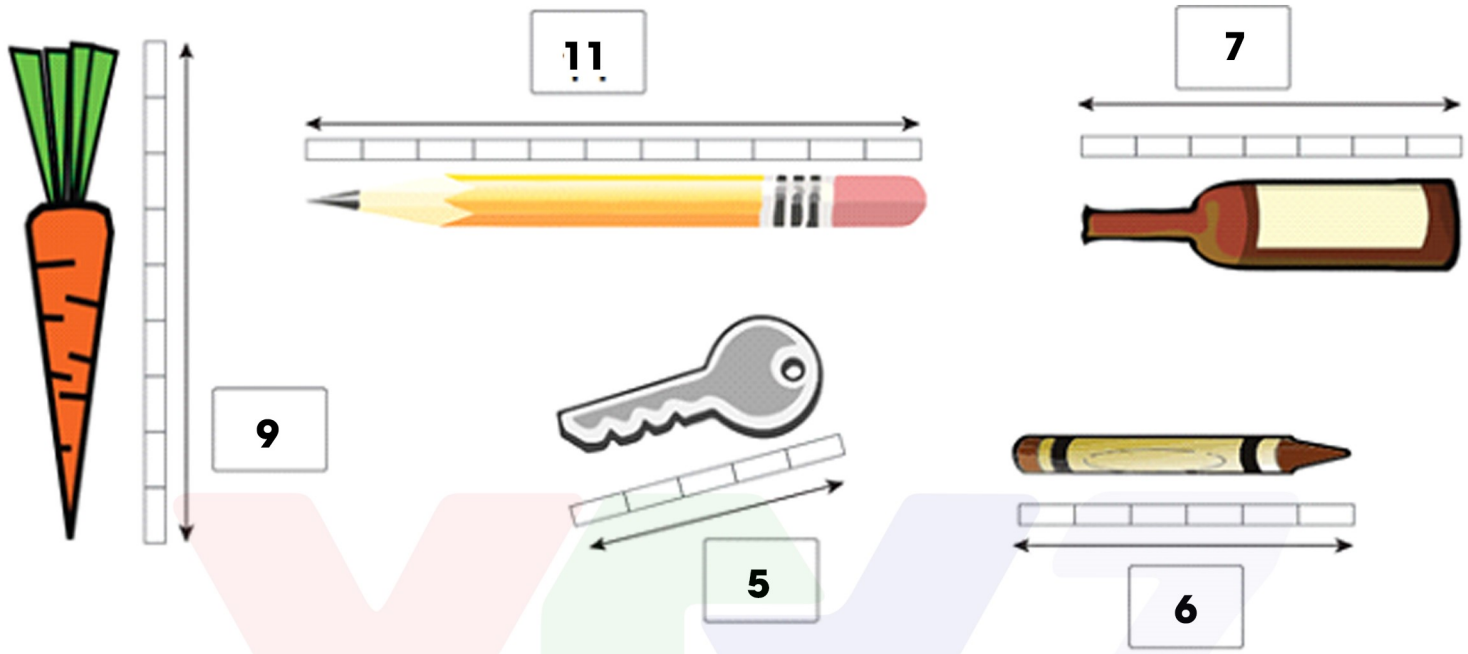

Viết số thích hợp chỉ chiều dài của các vật vào ô trống (theo mẫu):

Kho Phiếu bài tập tại website: vtv7.vtv.vn