BÀI 20: Các số trong phạm vi 20

1.

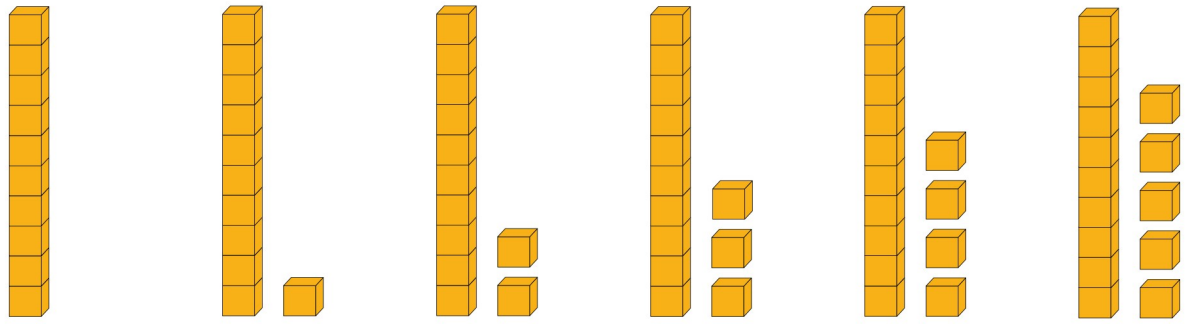

Đếm, đọc, viết các số sau (theo mẫu):

10	11	☐	☐	☐	☐
Mười	.....	.....	.....	.....	.....

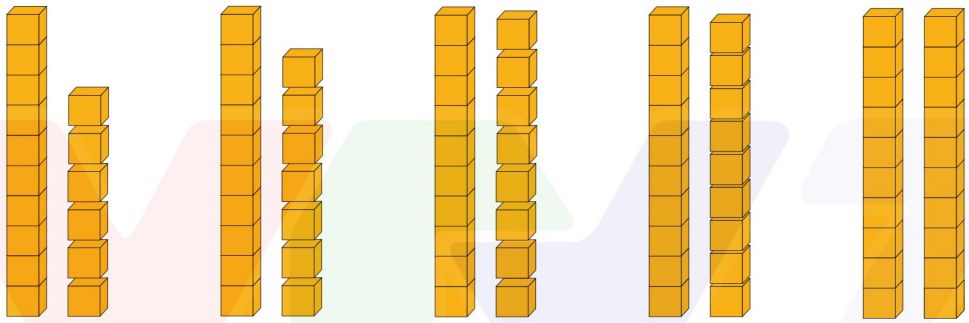

☐	☐	☐	☐	☐
.....	.....	.....	.....	.....

2. a) Số?

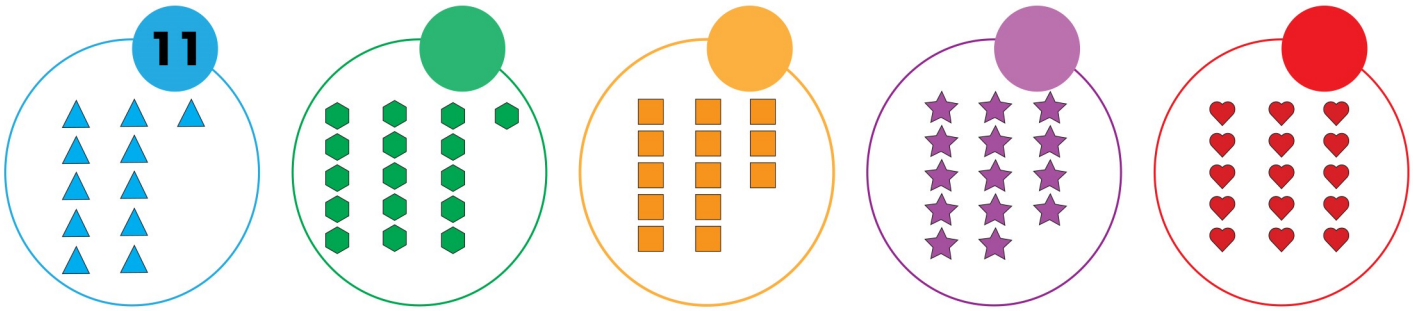

b)

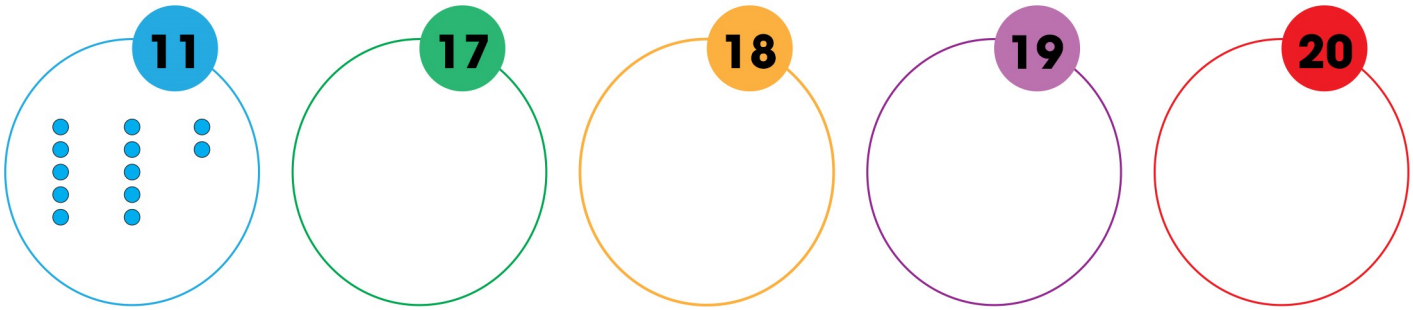

Vẽ thêm cho đủ số chấm tròn:

Kho Phiếu bài tập tại website: vtv7.vtv.vn

BÀI 20: Các số trong phạm vi 20

3.

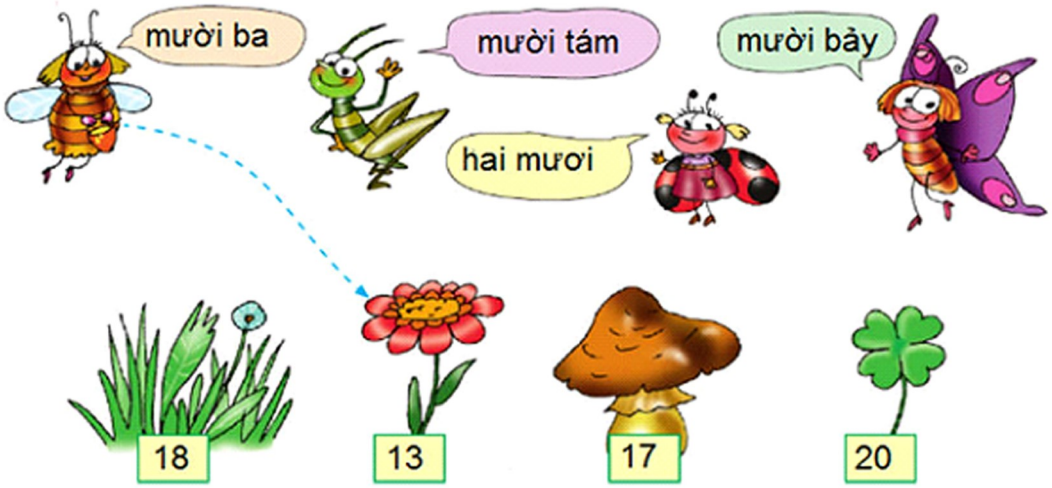

Nối (theo mẫu):

4. Số?

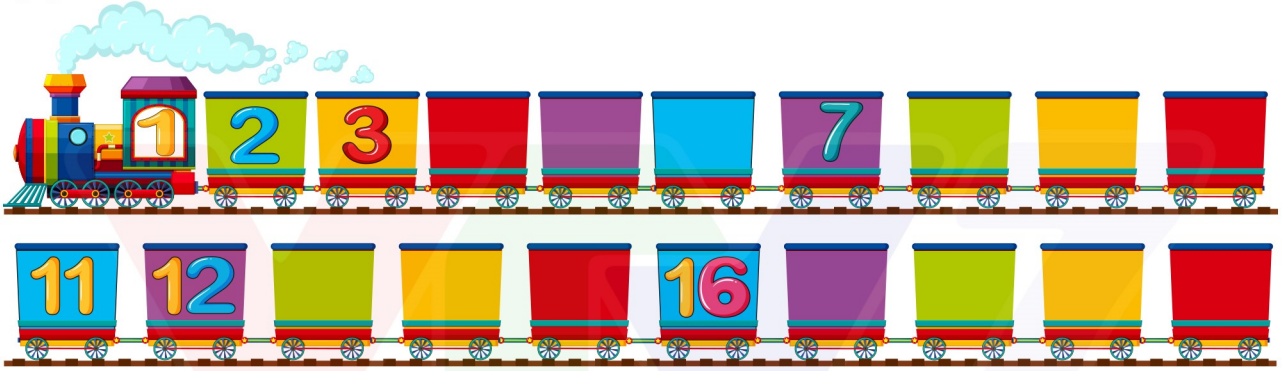

5.

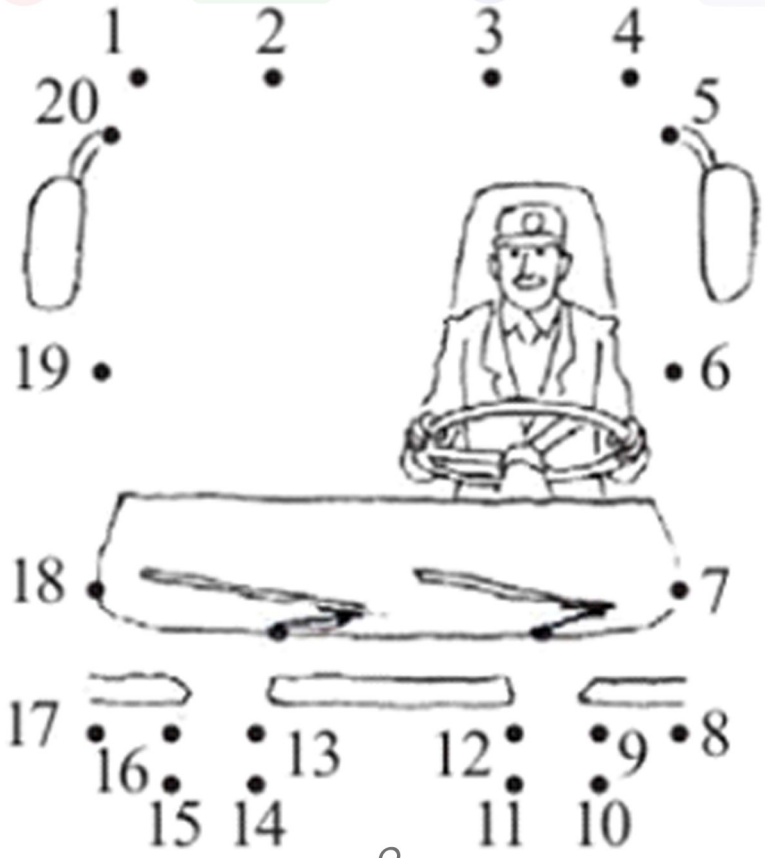

Nối các số sau theo thứ tự từ 1 đến 20 rồi tô màu em thích:

Kho Phiếu bài tập tại website: vtv7.vtv.vn

BÀI 20: Các số trong phạm vi 20

1.

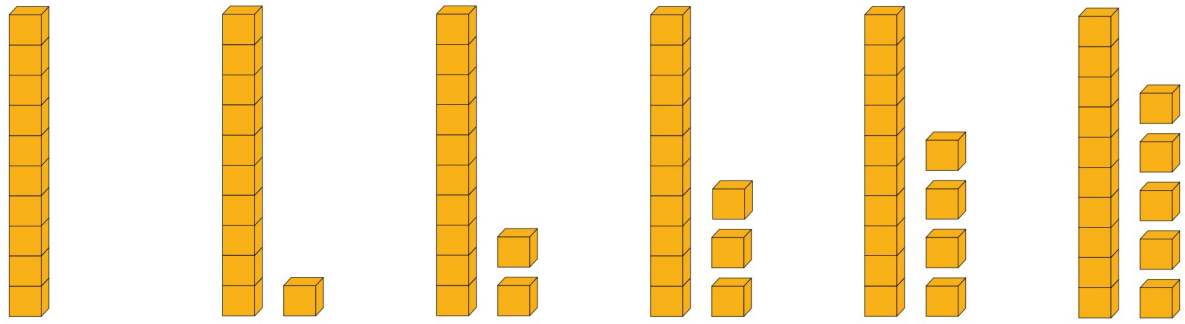

Đếm, đọc, viết các số sau (theo mẫu):

10	11	12	13	14	15
Mười	.....	Mười hai	Mười ba	Mười bốn	Mười lăm

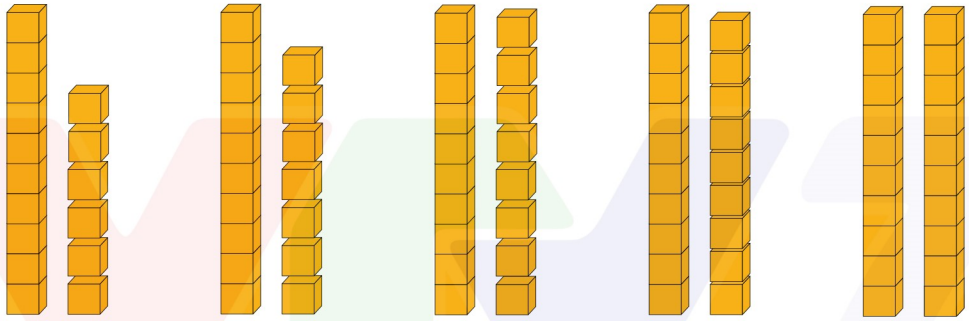

16	17	18	19	20
Mười sáu	Mười bảy	Mười tám	Mười chín	Hai mươi

2. a) Số?

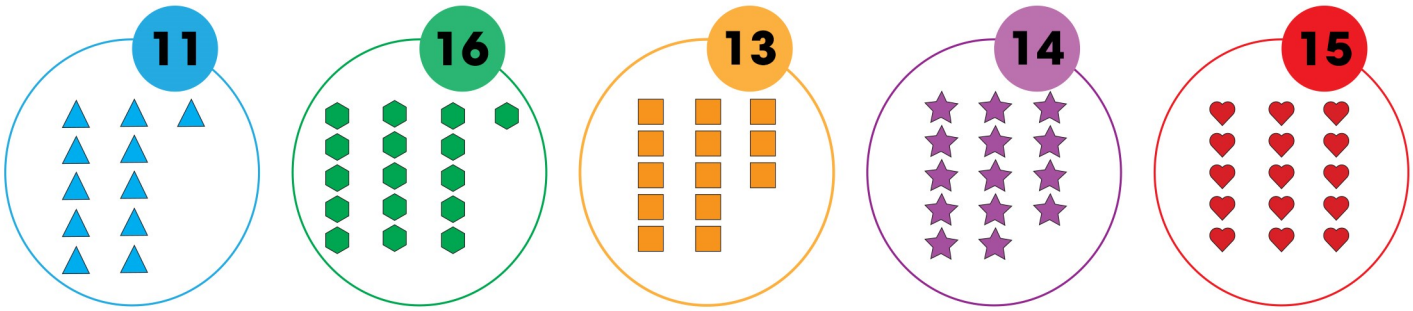

b)

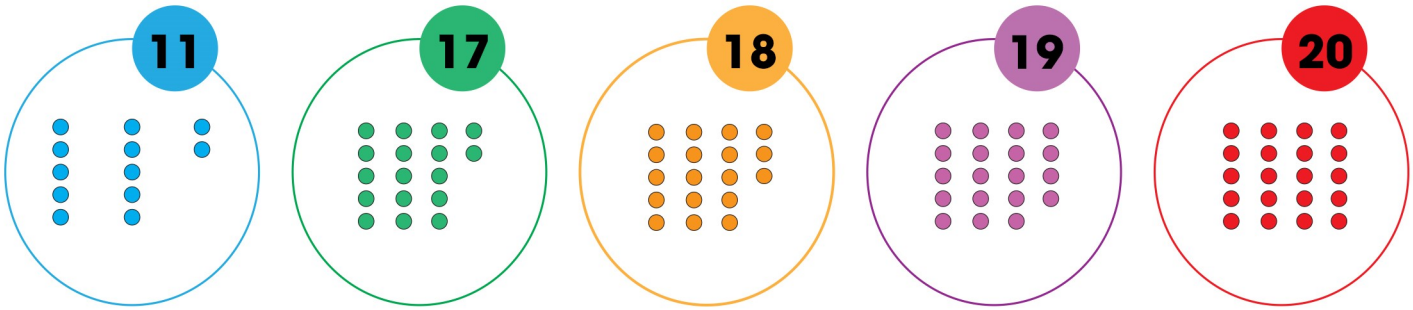

Vẽ thêm cho đủ số chấm tròn:

Kho Phiếu bài tập tại website: vtv7.vtv.vn

BÀI 20: Các số trong phạm vi 20

3.

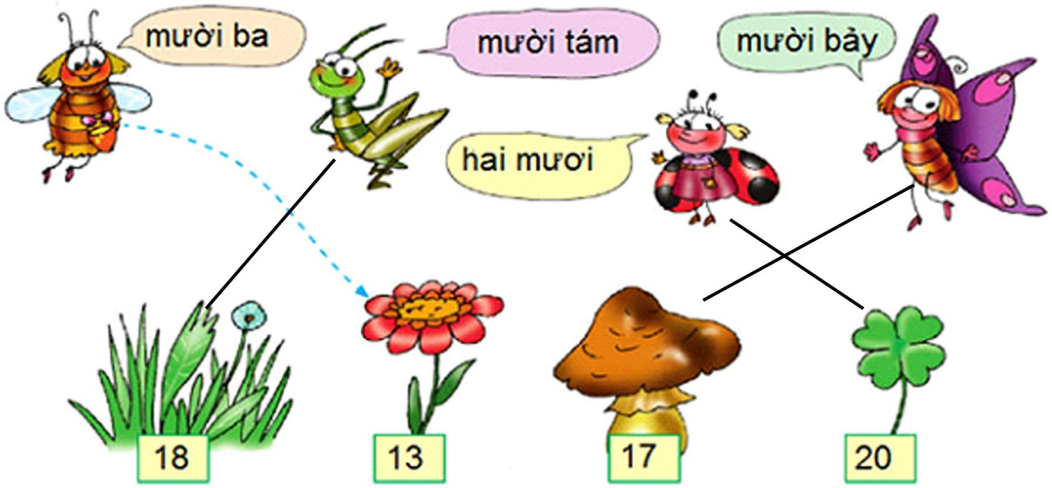

Nối (theo mẫu):

4. Số?

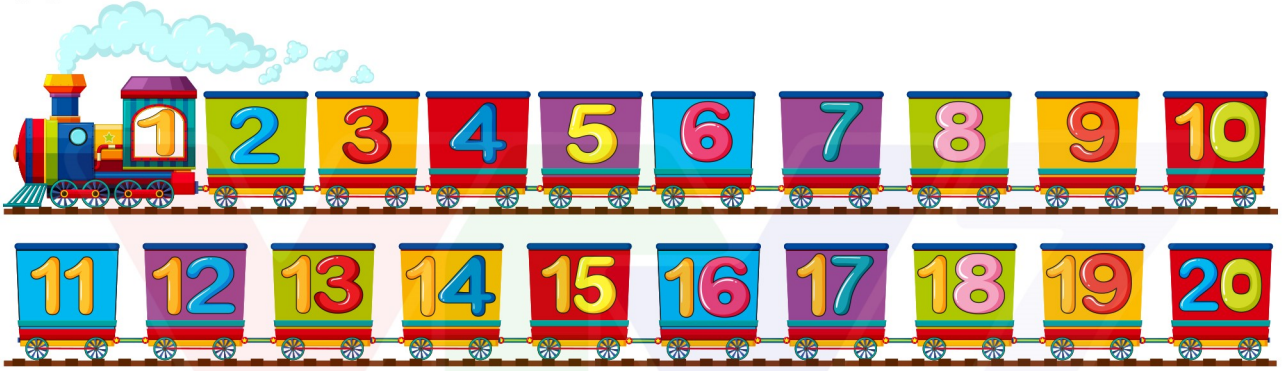

5.

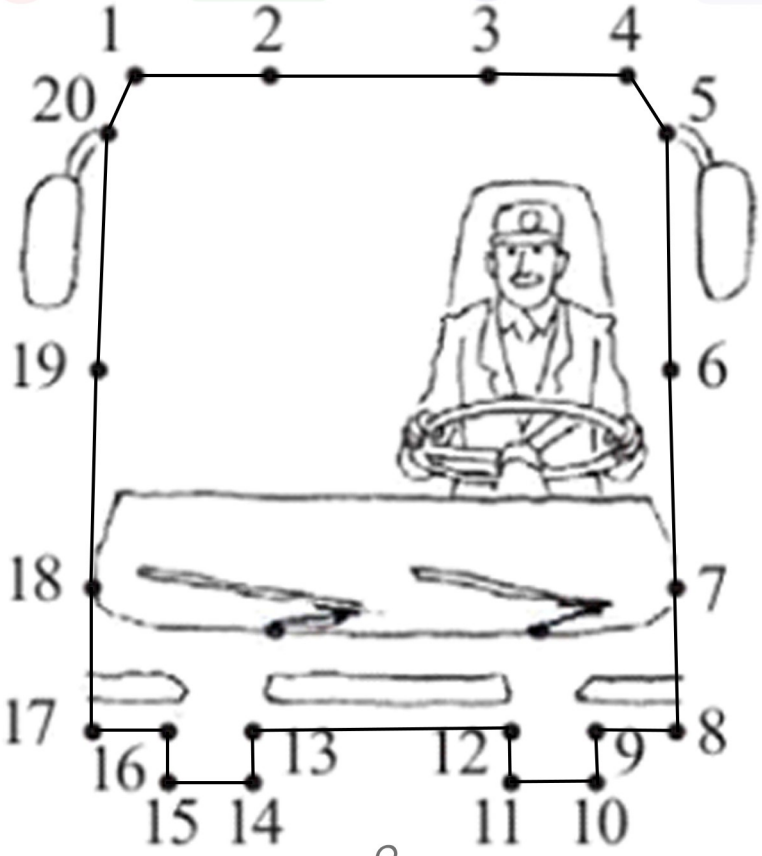

Nối các số sau theo thứ tự từ 1 đến 20 rồi tô màu em thích:

Kho Phiếu bài tập tại website: vtv7.vtv.vn