Bài 14: Bảng trừ trong phạm vi 6

1. Nối (theo mẫu)

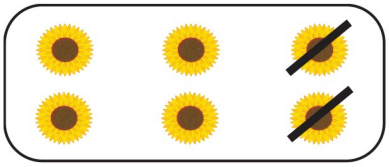

1

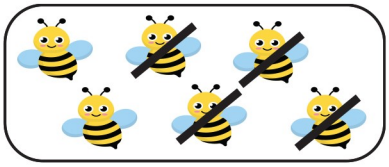

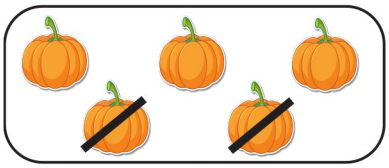

2

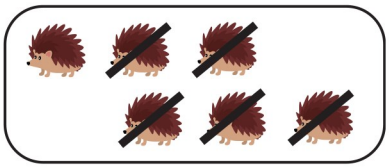

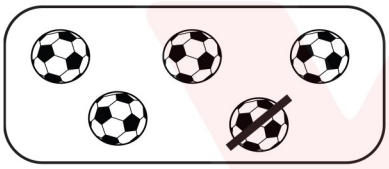

3

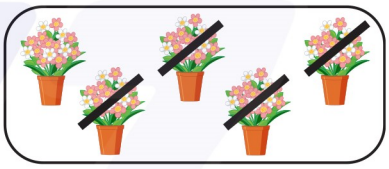

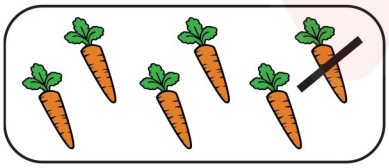

4

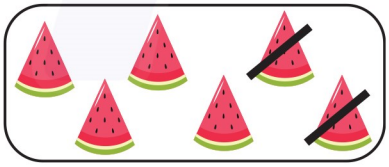

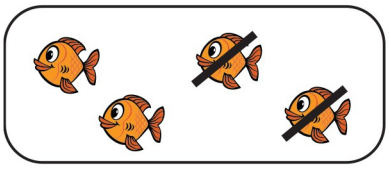

5

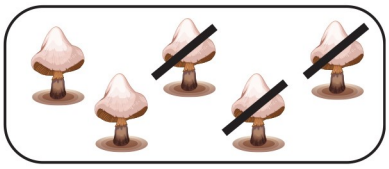

2. Tính nhẩm:

2 - 2 = ☐	4 - 0 = ☐	1 - 1 = ☐
3 - 3 = ☐	6 - 0 = ☐	1 - 0 = ☐
5 - 5 = ☐	1 - 0 = ☐	0 - 0 = ☐

Kho Phiếu bài tập tại website: vtv7.vtv.vn

Bài 14: Bảng trừ trong phạm vi 6

3. Số?

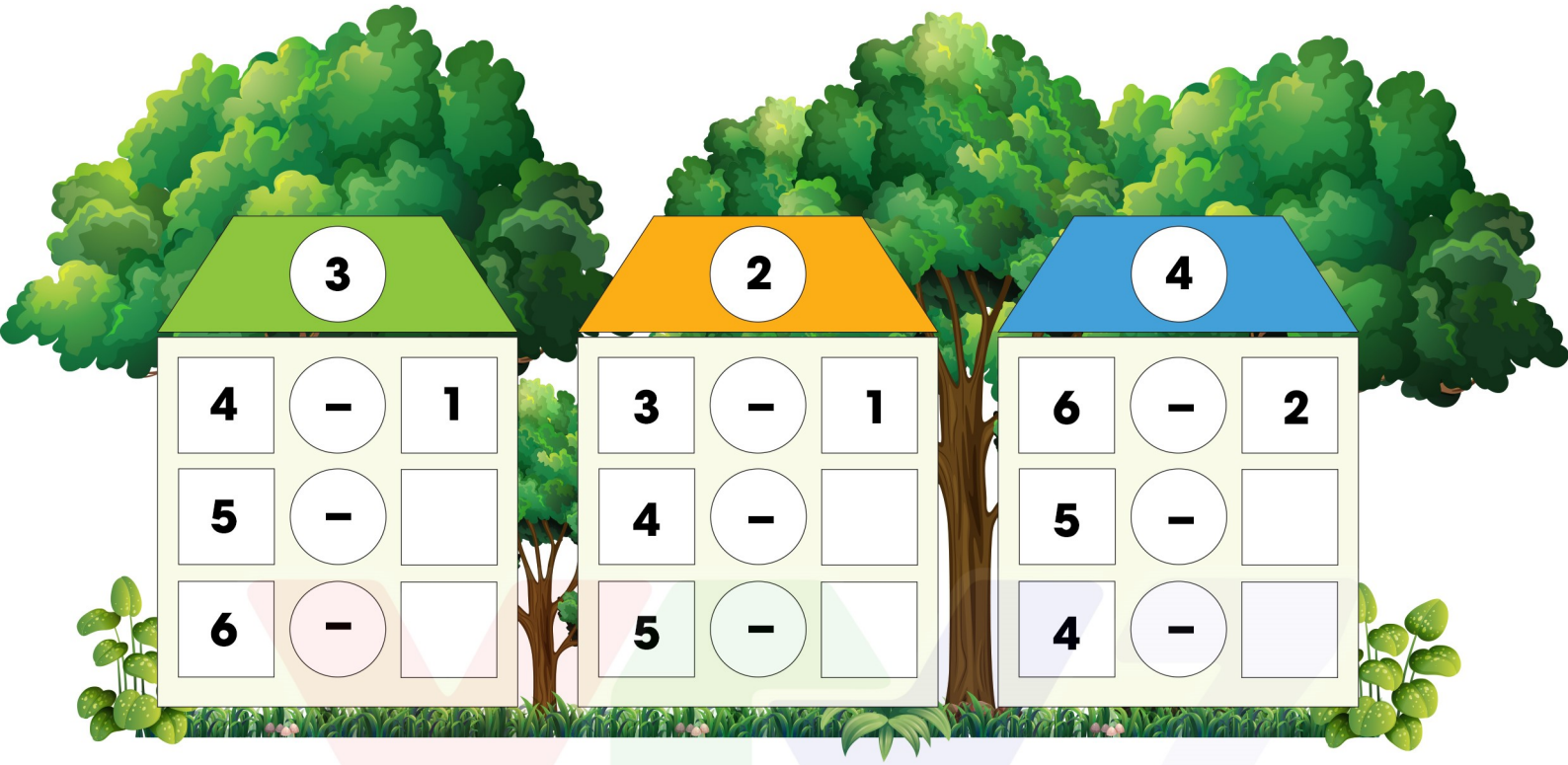

4. Số?

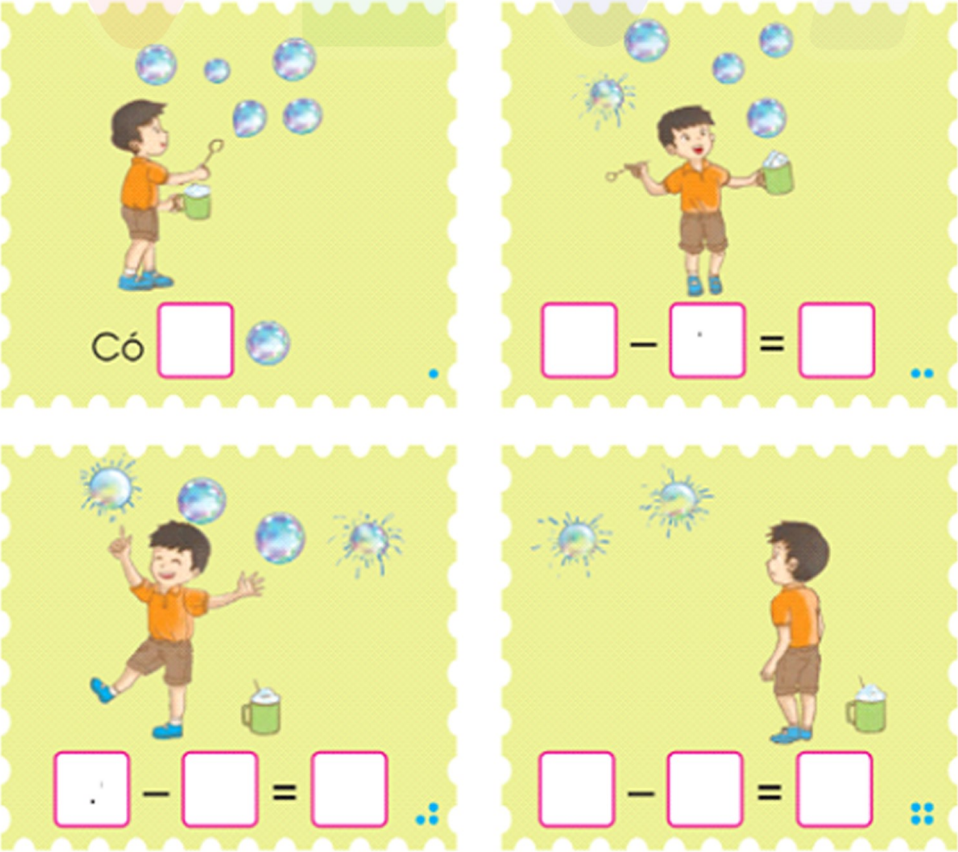

Kho Phiếu bài tập tại website: vtv7.vtv.vn

Bài 14: Bảng trừ trong phạm vi 6

1.

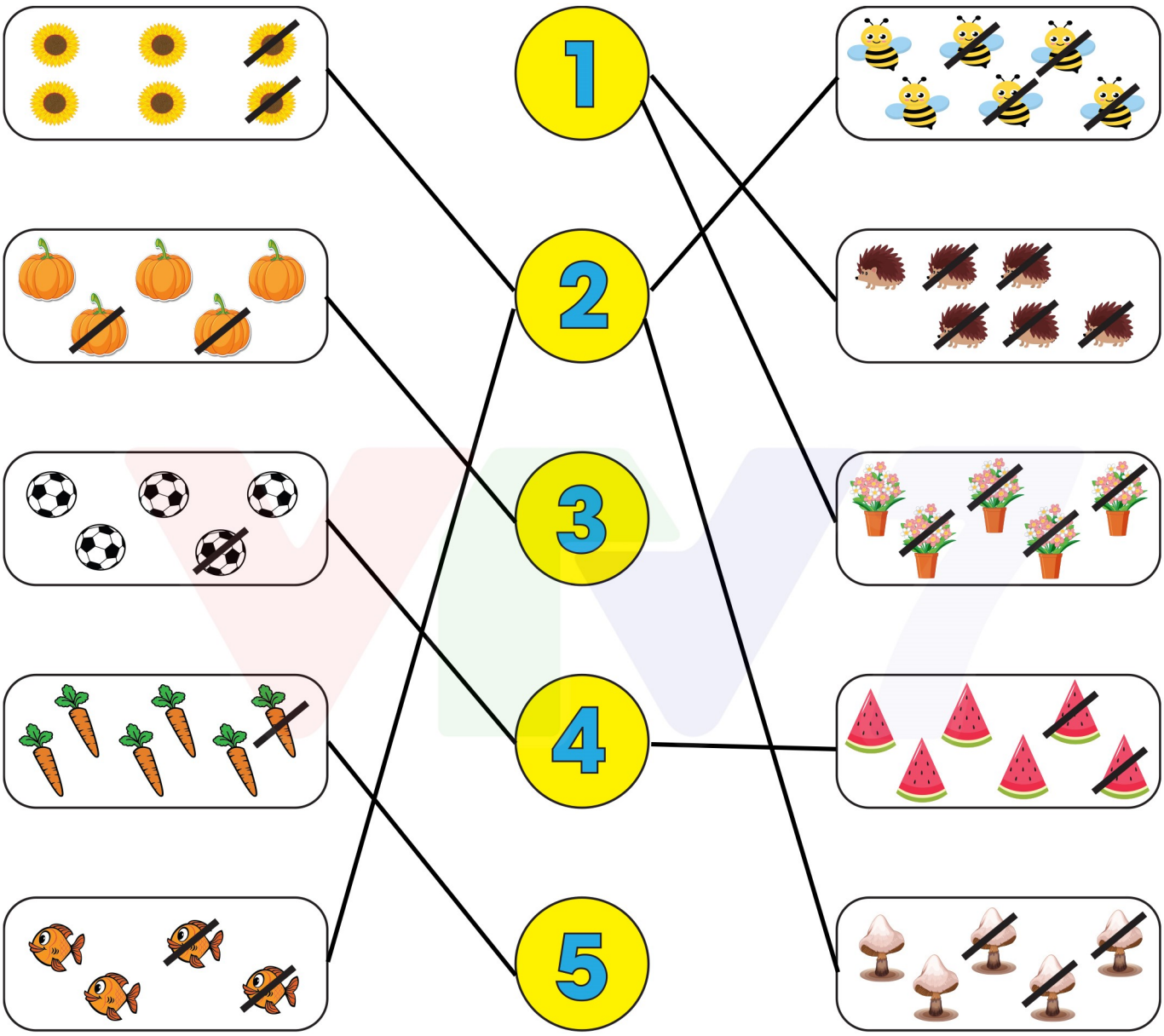

Nối (theo mẫu)

2. Tính nhẩm:

2 - 2 = 0	4 - 0 = 4	1 - 1 = 0
3 - 3 = 0	6 - 0 = 6	1 - 0 = 1
5 - 5 = 0	1 - 0 = 1	0 - 0 = 0

Kho Phiếu bài tập tại website: vtv7.vtv.vn

Bài 14: Bảng trừ trong phạm vi 6

3. Số?

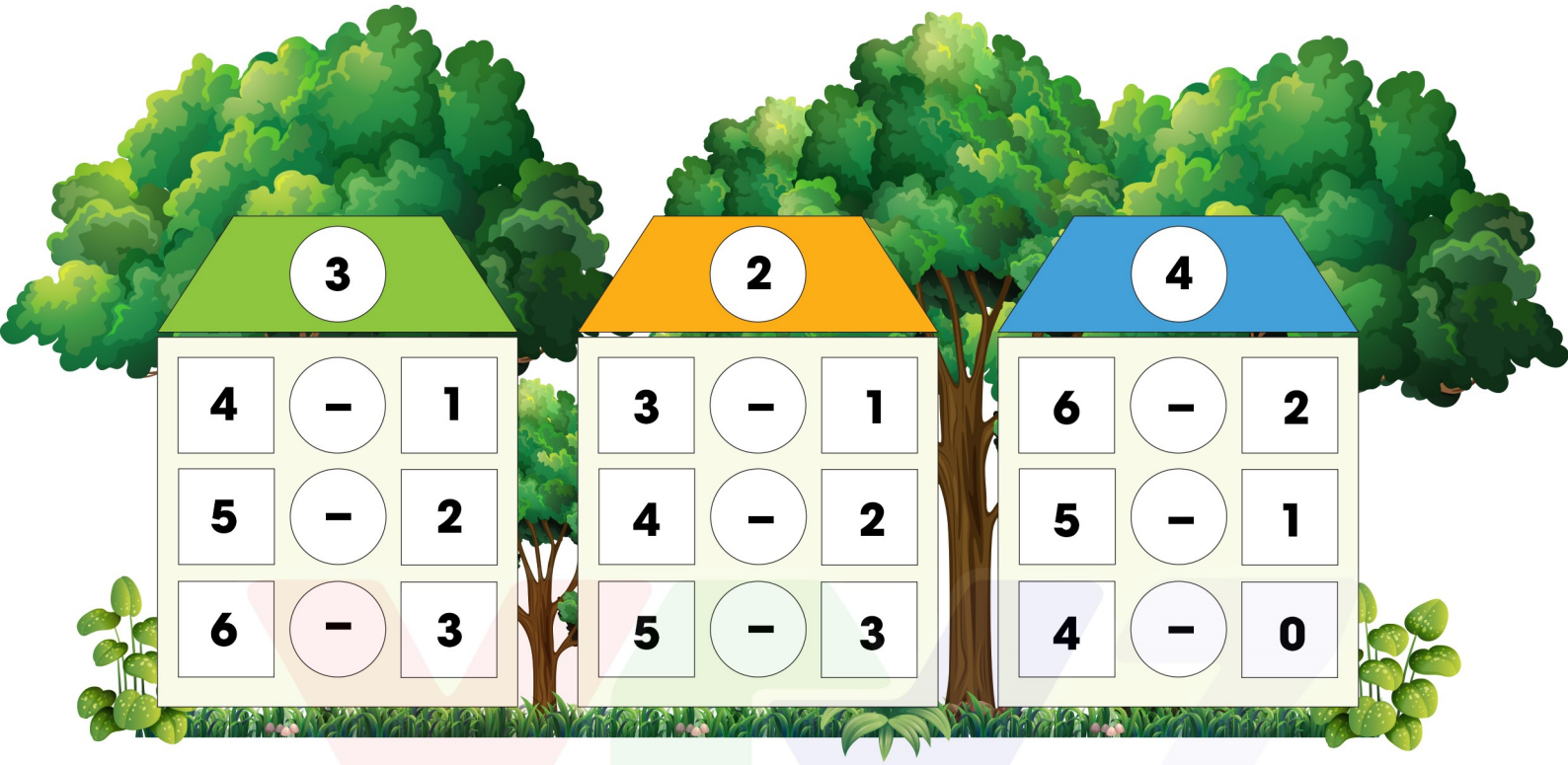

4. Số?

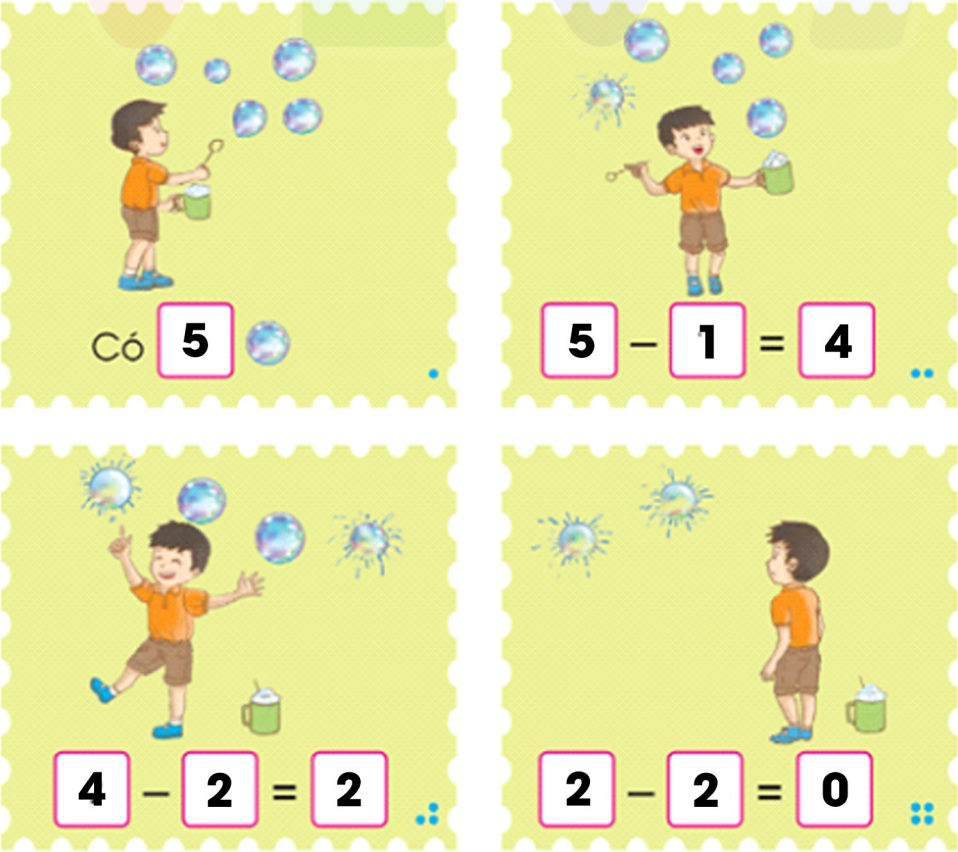

Kho Phiếu bài tập tại website: vtv7.vtv.vn